Make the amount shown with multilink cubes. Count them. Then complete the sentences below.

Build	Count	Complete
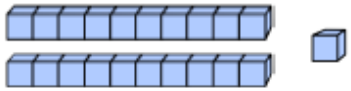		There are ____ tens. There is ____ one.
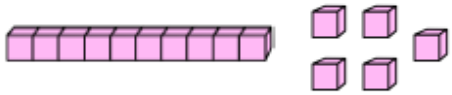		There is ____ ten. There are ____ ones.
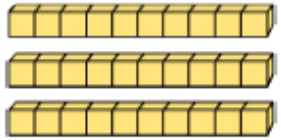		There are ____ tens. There are ____ ones.
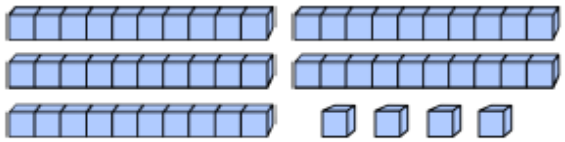		There are ____ tens. There are ____ ones.
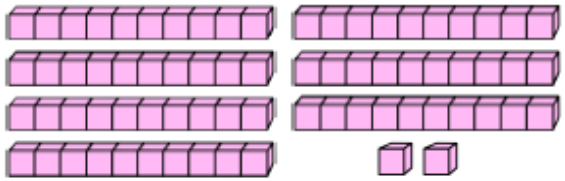		There are ____ tens. There are ____ ones.